Connaissance des nombres	La monnaie : euros et centimes d'euros	7

Colorie les pièces pour avoir la somme indiquée.

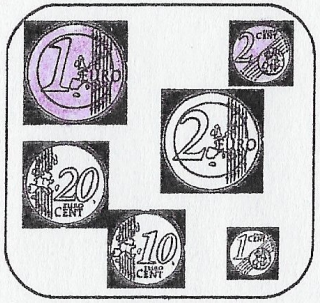

1 € et 2 c

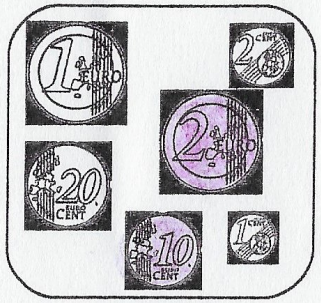

2 € et 10 c

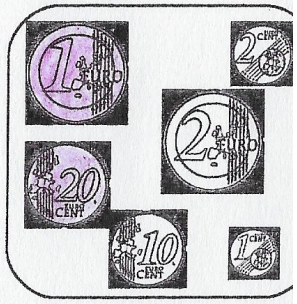

1 € et 20 c

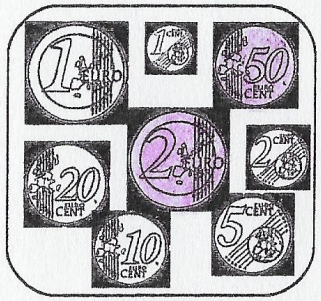

2 € et 50 c

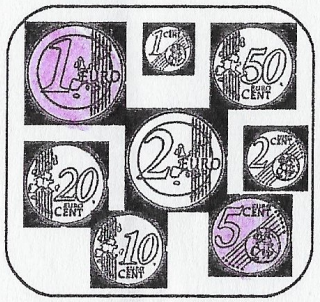

1 € et 5 c

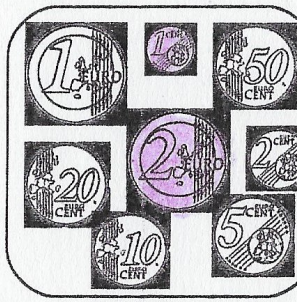

2 € et 1 c

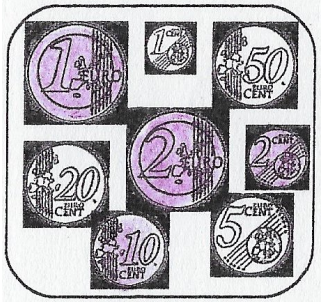

3 € et 12 c

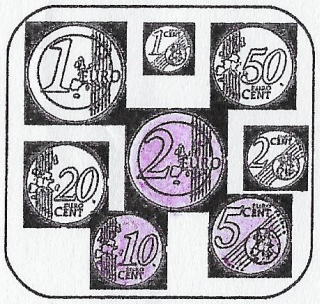

2 € et 15 c

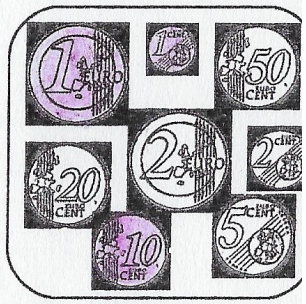

1 € et 11 c

Connaissance des nombres	La monnaie : euros et centimes d'euros	6

Colorie la pièce qui a le plus de valeur.

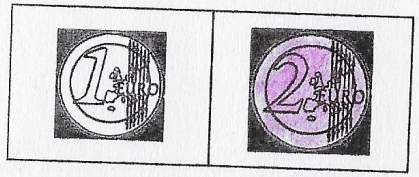

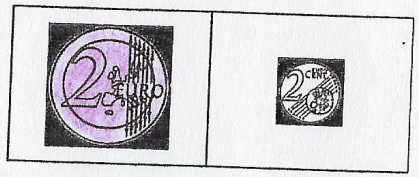

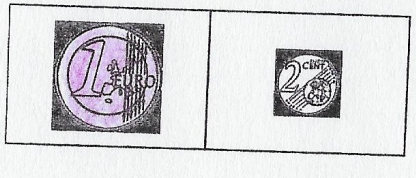

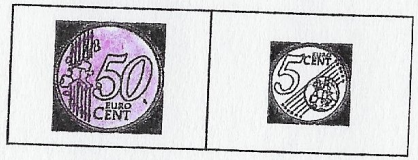

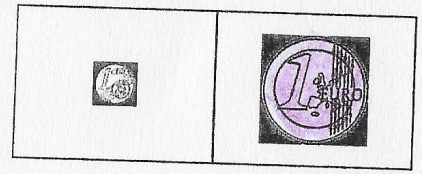

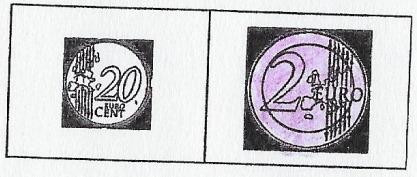

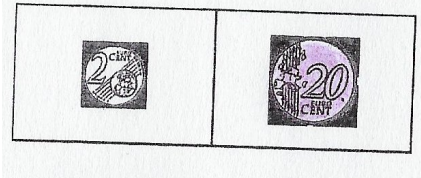

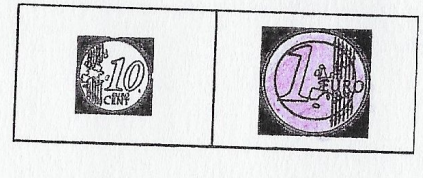

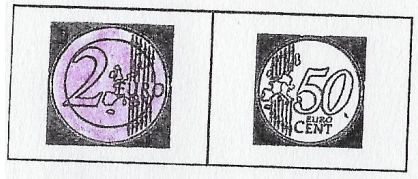

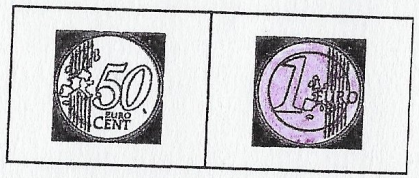

	Connaissance des nombres	La monnaie : euros et centimes d'euros	8

Colorie les pièces pour avoir la somme indiquée.

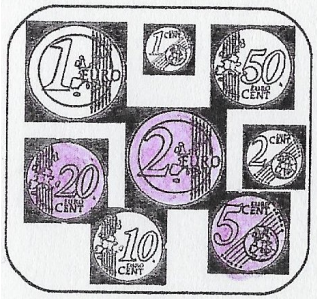

2 € et 25 c

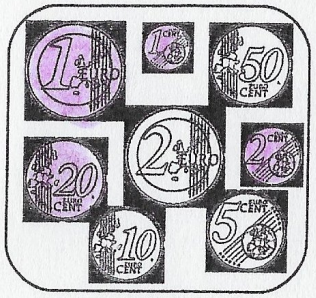

1 € et 23 c

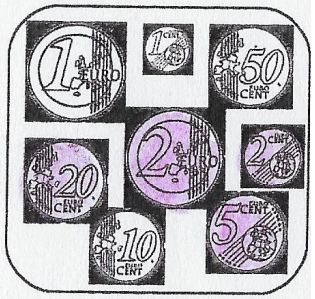

2 € et 27 c

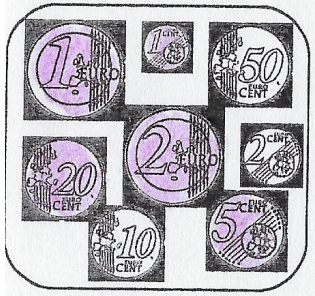

3 € et 26 c

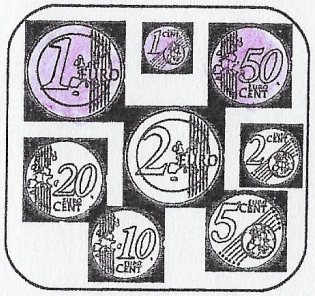

1 € et 51 c

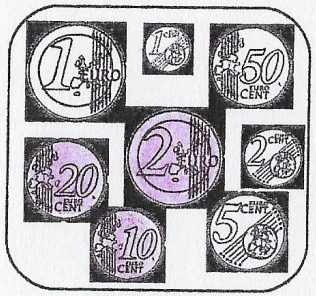

2 € et 30 c

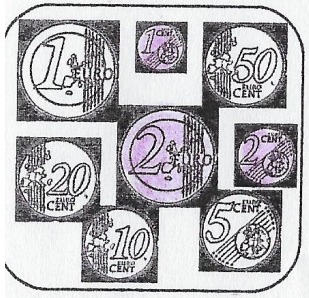

2 € et 3 c

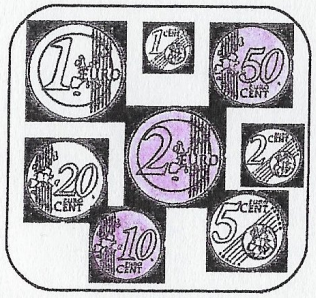

2 € et 60 c

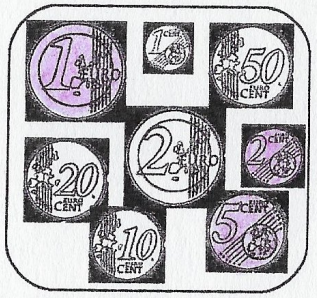

1 € et 7 c

	Connaissance des nombres	La monnaie : euros et centimes d'euros	9

Indique la somme contenue dans chaque porte-monnaie.

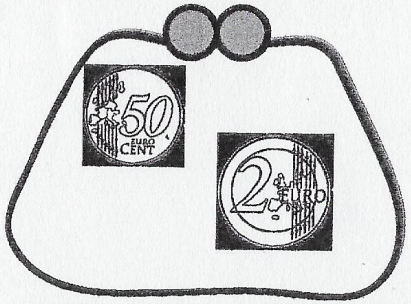

2 € 50 c

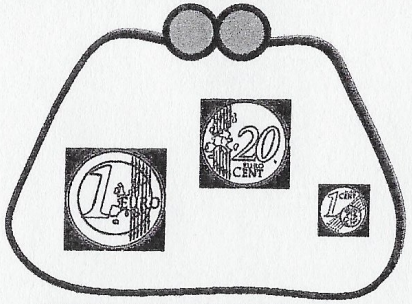

1 € 21 c

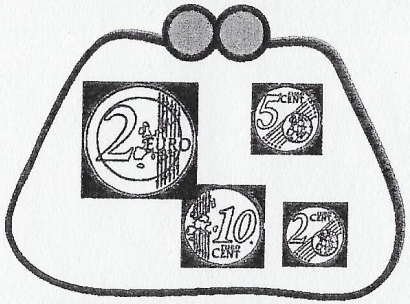

2 € 17 c

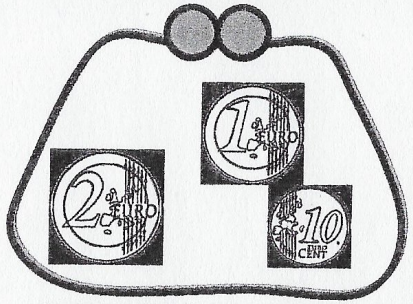

3 € 10 c

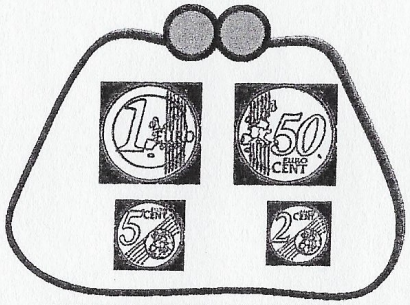

1 € 57 c

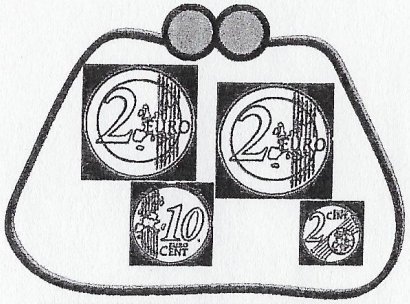

4 € 12 c